KENDRIYA VIDYALAYA BEML NAGAR

WORKSHEET- APRIL

CLASS: VI SUBJECT: ENGLISH LESSON: WHO DID PATRICK'S HOMEWORK?

1. Write the meaning of the following words :-

i) Shrieked - _____ **ii)** Hamper - _____

iii) Glitch - _____ **iv)** Chorses - _____

2. Use the following phrases and fill in the blanks :-

out of luck	mystery	true to his word	chores
semester	between you and me	look up	

1. Some people find house hold _____ a bore, but I like to help at home.

2. Who stole the diamond is still a _____.

3. This _____ we are going to have a class exhibition.

4. _____, the elf began to help Patrick.

5. Can you _____ this word in the dictionary ?

6. I started early to be on time, but I was _____ . There was a traffic jam !

7. She says she's got a lot of books, but _____ I think most of them are borrowed.

3. Answer the following questions :-

1. Why did the little man grant Patrick a wish?

Ans: _____

_____

2. What was Patrick's wish ?

Ans: _____

_____

4. Read the following passages carefully and answers the questions given below:

PATRICK never did homework. "Too boring," he said. He played hockey and basketball and Nintendo instead. His teachers told him, "Patrick! Do your homework or you won't learn a thing." And it's true, sometimes he did feel like an ignoramus. But what could he do? He hated homework.

1. What is Nintendo?

Ans: _____ .

2. Why did Patrick not do homework?

Ans: _____ .

3. What warning did his teachers give him?

Ans: _____ .

4. What do you feel about doing your homework ?

Ans: _____

_____

विद्यालय बी.ई.एम.एल नगर के.जी.एफ -५६३११५

कक्षा -6 हिंदी सेतु कार्यपत्रक नाम-_____

सही अक्षर पर गोला लगाओ

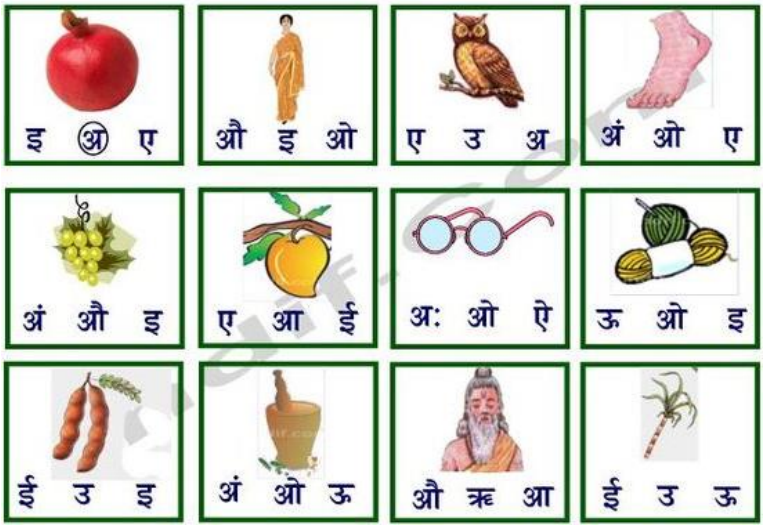

चित्रों की सहायता से सही वर्ण भरकर वर्ग पहेली पूरा करिए |

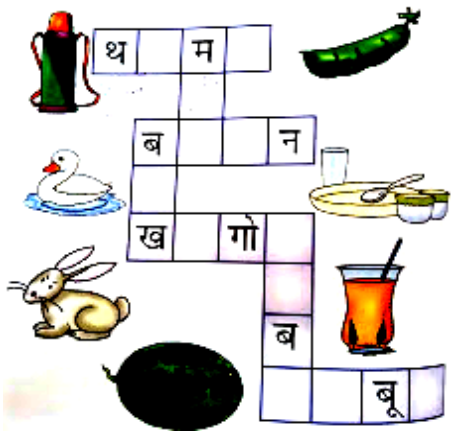

नीचे दिए गए शब्द जाल में से 2 या 3 वर्णों से बनने वाले 10 अर्थपूर्ण शब्दों को ढूँढ़कर लिखिए |

म	म	र	प	ब	ट	न	र
घ	प	ख	म	ह	च	म	न
ऊ	ल	ल	ई	ल	छ	ब	स
क	च	र	ट	ह	ल	ट	क
उ	छ	ल	ब	न	ई	ख	य
ट	ज	म	य	र	ग	ल	व
प	ब	म	ज	स	ड़	क	न
व	ट	ग	य	र	म	ल	म
न	ख	र	श	ल	ग	म	ल

वर्णों को सही क्रम में लगाकर दोबारा लिखिए											
1	त्र	क्ष	ज्ञ								
2	म	प	भ	फ	ब						
3	स	ष	ह	श							

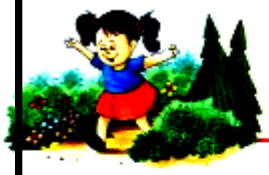

चित्र देख कर सही शब्द पर ◯ लगाइए |

उपवन
अमरस
सरकस

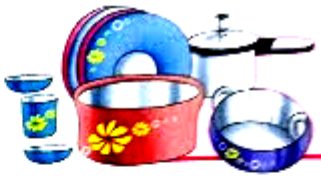

बरतन
अजगर
खटमल

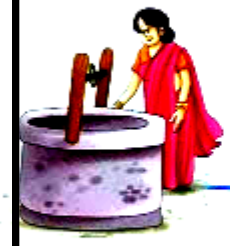

कटहल
दशरथ
पनघट

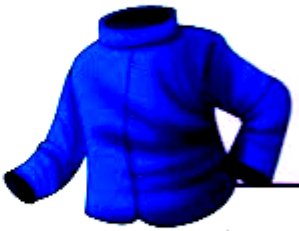

अचकन
पचपन
शरबत

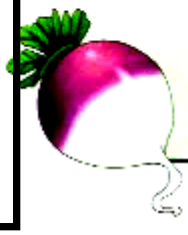

शलजम
तरकश
अदरक

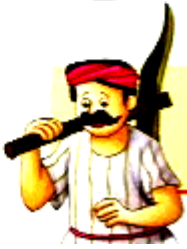

हलधर
अदरक
उपवन

मात्राओं का प्रयोग कर 2 शब्द बनाइए |

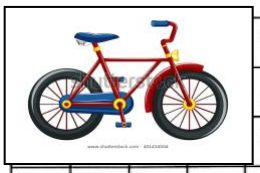

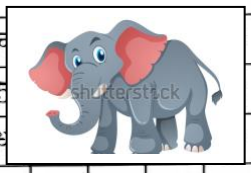

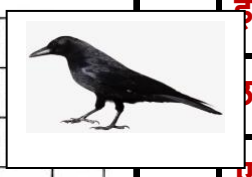

शब्द बनाओ –

12	13	14	15	16	17	18	19	20	21	22
				श				ढ़	ड	
23	24	25	26	27	28	29	30	31	32	

स इ क ल

ह थ

क व

ज	ग
7	3

4	24

29	32	1

19	25

20	24	3	15

2	24	25

17	23	17

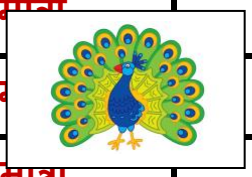

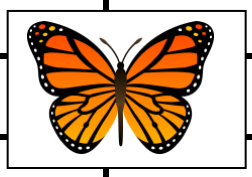

म र

त त ल

आ मात्रा		
ऊ मात्रा		
इ मात्रा		
अं मात्रा		

चित्र देखकर उचित मात्रा लगाइए |

KENDRIYA VIDYALAYA BEML NAGAR

BRIDGE COURSE WORKSHEET 1

CLASS : VI SUBJECT : MATHS

I.

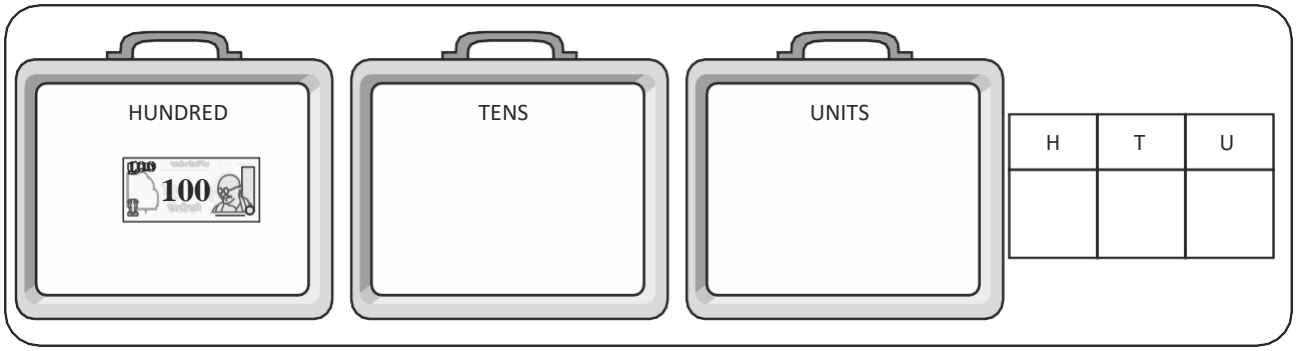

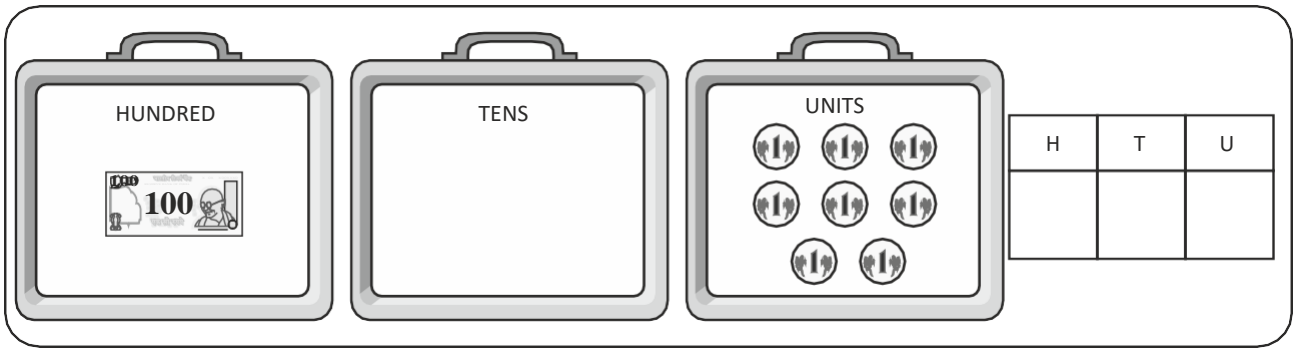

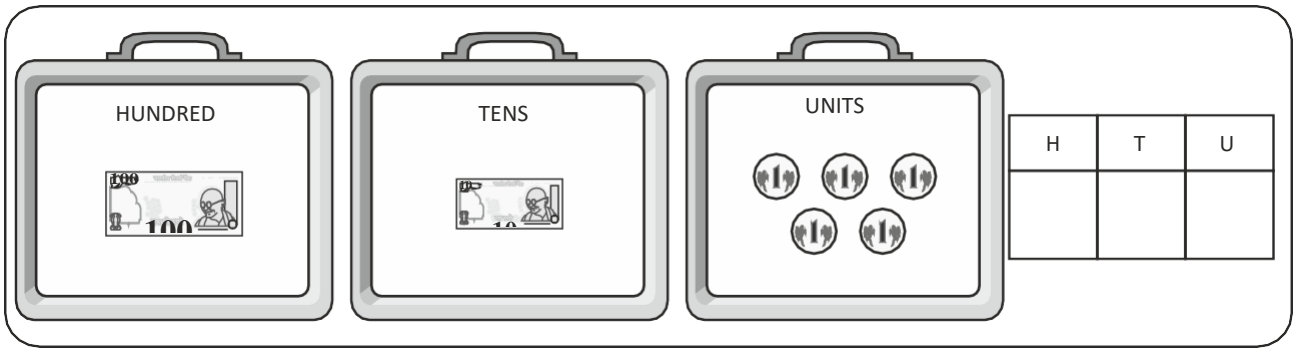

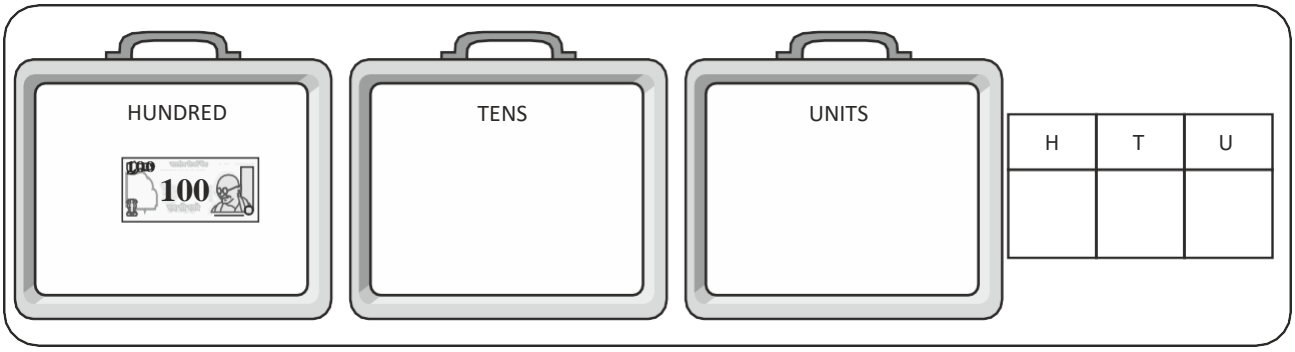

How many rupees? Write the numbers in the boxes.

HUNDRED
100
TENS
UNITS
H
T
U

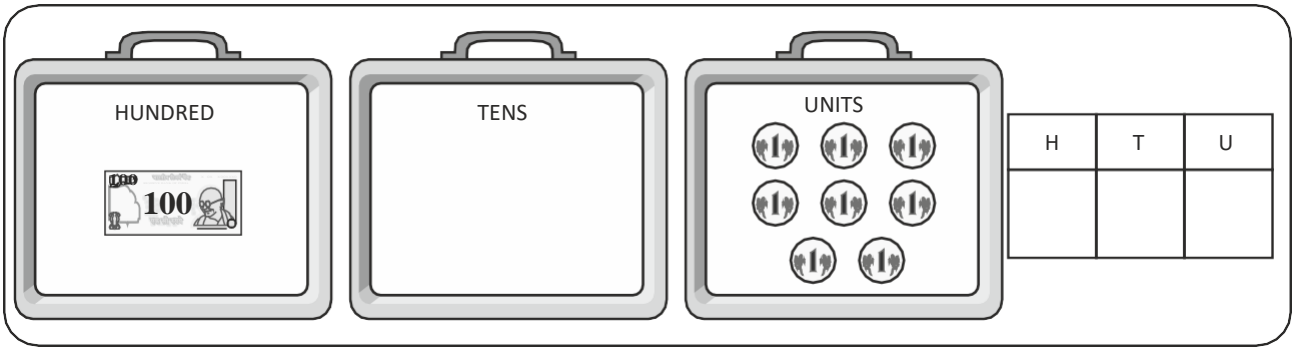
HUNDRED
100
TENS
UNITS
H
T
U

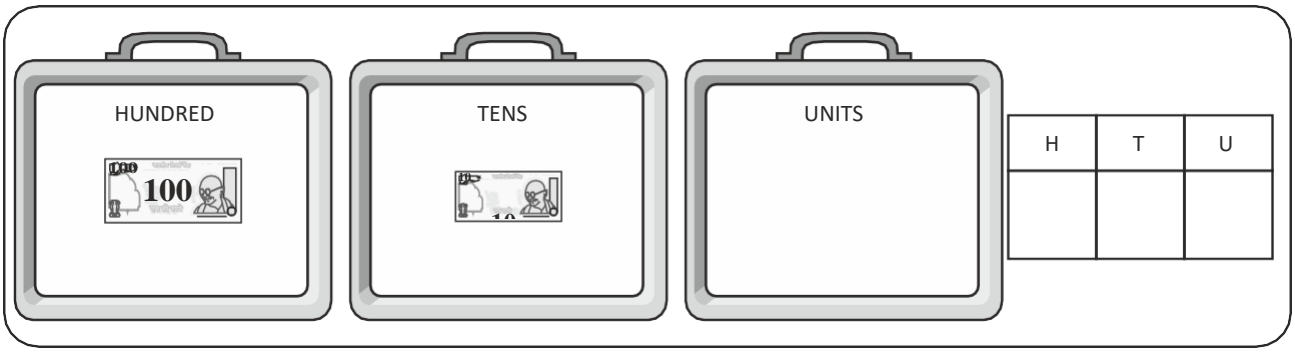
HUNDRED
100
TENS
UNITS
H
T
U

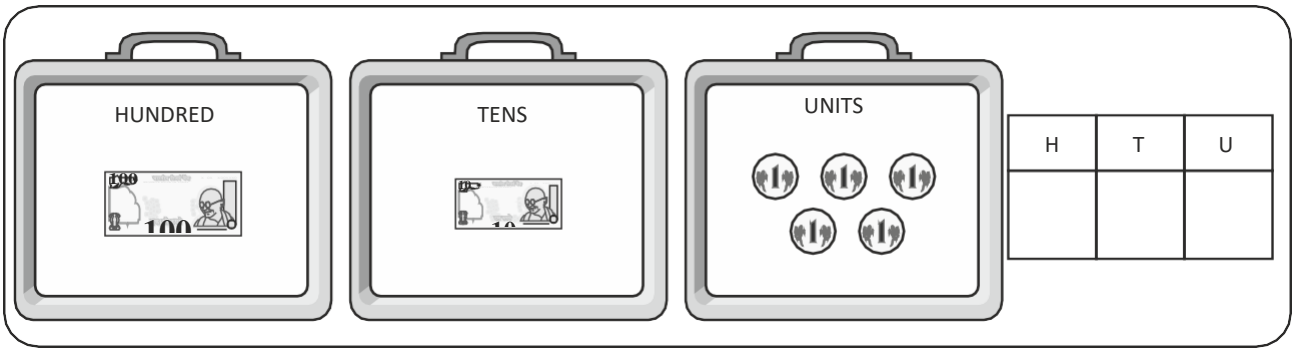
HUNDRED
TENS
UNITS
H
T
U

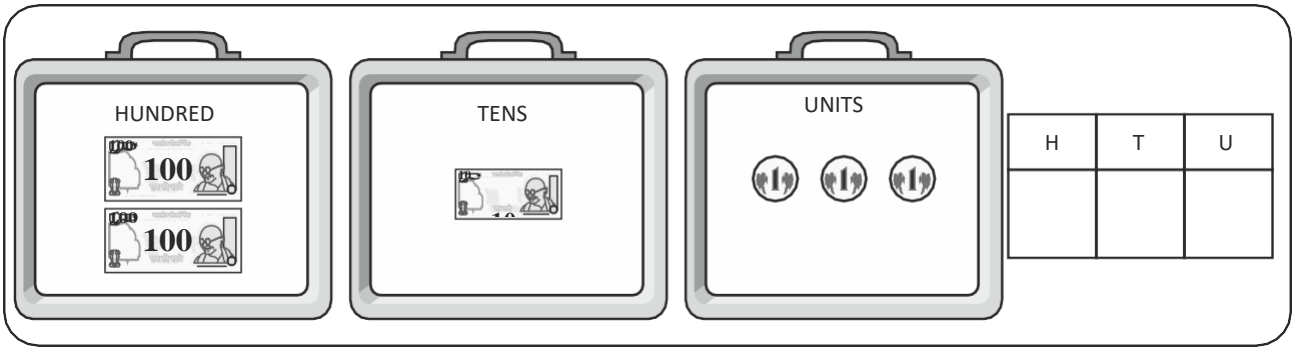
HUNDRED
100
100
TENS
UNITS
H
T
U

II. Write the numbers in sequence

81	82					
97	98					
995	996					

III. Write the numbers in each row in ascending form.

a) 2202, 2002, 2022, 2220

_____

b) 476902, 4798, 49280, 3427

_____

7. मञ्जूषातः पदं चित्वा रिक्तस्थानानि पूरयत—

(मंजूषा से पद का चयन करके रिक्तस्थानों की पूर्ति करें)

नृत्यन्ति	गर्जतः	धावति	चलतः	फलन्ति	खादति

(क) मयूराः ..... । (ख) गजौ ..... ।

(ग) वृक्षाः ..... । (घ) सिंहौ ..... ।

(ङ) वानरः ..... । (च) अश्वः ..... ।

उत्तरम्— (क) मयूराः **नृत्यन्ति।** (ख) गजौ **चलतः।**

(ग) वृक्षाः **फलन्ति।** (घ) सिंहौ **गर्जतः।**

(ङ) वानरः **खादति।** (च) अश्वः **धावति।**

8. सः, तौ, ते इत्येतेभ्यः उचितं सर्वनामपदं चित्वा रिक्तस्थानानि पूरयत—

(सः, तौ, ते–इनमें से उचित सर्वनामपद का चयन करके रिक्तस्थानों की पूर्ति करें)

यथा—अश्वः धावति। — **सः** धावति।

(क) गजाः चलन्ति। — ..... चलन्ति।

(ख) छात्रौ पठतः। — ..... पठतः।

(ग) वानराः क्रीडन्ति। — ..... क्रीडन्ति।

(घ) गायकः गायति। — ..... गायति।

(ङ) मयूराः नृत्यन्ति। — ..... नृत्यन्ति।

उत्तरम्— (क) **ते** चलन्ति। (ख) **ते** पठतः।

(ग) **ते** क्रीडन्ति। (घ) **सः** गायति।

(ङ) **ते** नृत्यन्ति।

KENDRIYA VIDYALAYA BEML NAGAR-563115
BRIDGE COURSE (WORKSHEET-1)
SUB: SCIENCE
CLASS:VI 2020-21

1. The SI unit of speed is:
   a) m/s
   b) cm/kg
   c) km/h

2. The process by which the plant makes their food is called:
   a) Transpiration
   b) Photosynthesis
   c) Translocation

3. Plants do not breathe.
   a) True
   b) False

4. There are_____ planets in our solar system.
   a) 7
   b) 8
   c) 9

5. The moon is:
   a) Satellite
   b) Plant
   c) Round

6. The movement of the earth on its axis is called:
   a) Revolution
   b) Rotation
   c) Motion

7. The collection of million stars is called_____.

8. We can walk on the moon easily
   a) True
   b) False

9. We can see through easily_____objects.
10. Which are the components of food that provide energy?

11. Which component of food helps in body building?
12. Which component of food is needed for growth and maintenance?
13. Which component of food that protects us from diseases?
14. Nails, hairs are made up of_____.
15. Name the food rich in carbohydrates.
16. Name the food rich in protein.
17. Name the food rich in fats.
18. Name the food rich in vitamins.
19. What is dietary fiber?
20. Define balanced diet.
21. Define deficiency diseases.
22. What are the symptoms of deficiency of carbohydrates?
23. Name 2 deficiency diseases caused due to protein.
24. Name 2diseases caused due to deficiency of vitamins in diet.
25. Name 2 deficiency diseases caused due to lack of minerals.
26. What is dehydration?

Class: VI **Subject: Social Science**

The Earth in the Solar System (Geography)

Key points :

1. **Celestial bodies:** All the objects that we see in the sky such as the sun, the moon ,the starts are called celestial bodies.

2. **Stars :** The stars are celestial bodies and have their own heat and light. The sun is also a star.

3. **Planet :** There are celestial bodies that do not have their own heat and light. They reflect the light they get from stars. We live on the earth, a Planet .

4. **Satellite :** A satellite is a smaller celestial body and revolves around the Planets. Moon is the only satellite of the earth.

5. The earth is a unique planet where life is possible due to water and air.

6. **Solar System :** The sun, eight planets, satellites and some other celestial bodies known as asteroids and meteoroids form the solar system.
7. The Pole star indicates the direction to the North.

8. **Constellation** : A group of stars forming various shapes is called a constellation

9. **Galaxy;** A huge system of stars is called Galaxy.

10. **Universe**: Universe is a vast, infinite heavenly space which comprises all the heavenly (celestial)bodies . It includes stars, Planets, dust or gases and several galaxies of stars.

****

Exercises:

Very short answer (One mark question)

I .Fill in the blanks :

1. The …… is a unique Planet.

2. A group of stars forming various shapes is called a …… .

3. Planets do not have their own……. and …… .

4. The ……. Star indicates the direction to the north.

5. …….. is the closest celestial body to our earth.

II. Draw a neat diagram of Solar System and name the planets.

****